Rounding

Name:	Class:	Date:

Mark	/ 12	%

1) Round to the nearest 10 [3]

a) 162

b) 196

c) 125

2) Round to the nearest 100 [3]

a) 808

b) 1088

c) 350

3) Round to the nearest 1000 [2]

a) 6357

b) 19020

4) Round to the nearest metre [1]

9.3 m

Copyright Mathster.com 2014. Licensed by Your School with permission to redistribute

5) Round to the nearest hundredth [1]

34.546 ☐

6) Round the numbers in the table. [1]

Number	Nearest 10	Nearest 100
242	240	
194		
717		
798		

7) Round the numbers in the table. [1]

Number	Nearest unit	Nearest tenth
4.22	4	
6.48		
4.51		
3.98		

Copyright Mathster.com 2014. Licensed by Your School with permission to redistribute

Solutions for the assessment Rounding

1) a) 160 b) 200

c) 130

2) a) 800 b) 1100

c) 400

3) a) 6000 b) 19000

4) 9 m

5) 34.55

6) 242 = 240, **200**
194 = **190**, **200**
717 = **720**, **700**
798 = **800**, **800**

7) 4.22 = 4, **4.2**
6.48 = **6**, **6.5**
4.51 = **5**, **4.5**
3.98 = **4**, **4**

Copyright Mathster.com 2014. Licensed by Your School with permission to redistribute